MINISTRY OF EDUCATION AND HIGHER EDUCATION

GRADE 12 EXAMS, 2008

GEOGRAPHY

2008

P/LAND NATIONAL EXAMINATION BOARD

SomExams

SOM EXAMS

Name.....

School.....……...

Roll Number.....……..

Puntland State of Somalia

Ministry of Education

Puntland National Examination Board

Form 4

GEOGRAPHY Examination

June 2008

Time 2 hours

Plus 10 minutes before the exam for reading through the paper

TOTAL TIME 2 hours 10 minutes

INSTRUCTIONS TO CANDIDATES

This paper consists of 18 printed pages.
Count them now. Inform the invigilator if there is any missing.

PART ONE: 10 Multiple Choice Questions	**10 marks**
PART TWO: 10 structured questions	**50 marks**
PART THREE: Extended questions	**40 marks**

- Answer **ALL** questions in part 1 and 2
- Answer **two** questions in part 3
- All answers must be written on this paper in the spaces provided immediately after each question.
- Rough work can be done on page 2.This will **not** be marked
- No extra paper is allowed
- If you make a mistake, cross out the incorrect answer clearly and write your correct answer.

Use this page for rough work, it will not be marked

©PNEB 2008

• www.somexams.com ✻ info@somexams.com © incooperation woth www.qalinqaad.com

PART ONE 10 [Marks]: Put a circle round the correct answer. There is only one answer for each question.

1. The process of rock stratification is directly related to
   A) the folding of rocks.
   B) the formation of sedimentary rocks.
   C) the break down of sedimentary rocks by erosion.
   D) the forces of tension in the earth's crust.

2. Atomic power is derived from a mineral called
   A) bauxite
   B) uranium
   C) graphite
   D) aluminium

3. A dormant volcano is one that
   A} has not recently erupted
   B} erupts periodically
   C} erupts violently
   D} has not erupted for a very long time

4. Which one of the following is not directly related to the water cycle?
   A}.Evaporation
   B} River erosion
   C} Condensation
   D} Infiltration

5. Which one of the following is a characteristic of both polar and mountain climate?
   A} Ice covering for most of the year.
   B} Less than 250 mm of rain annually
   C} Low summer rainfall
   D} Uniform annual temperature

©PNEB 2008

• www.somexams.com ✻ info@somexams.com © incooperation woth www.qalinqaad.com

6. Which of the following countries has the highest population density?
   A} India
   B} Australia
   C} Indonesia
   D} Singapore

7. *Hinterland* can be defined as:
   A} the area around a port
   B} the area served by a port
   C} the port area
   D} the area connected to a port byroad and rail communications

8. What is the main cause of rural-urban migration in Puntland?
   A} Urban centers have employment and better social amenities than rural areas
   B} Rural areas have greater population densities than urban areas
   C} Agriculture cannot be practiced in rural areas
   D} It is a government policy to improve on urbanization.

9. Over fishing means catching:
   A} more large fish than small fish
   B} fish larger than standard size
   C} fish outside the international fishing territories
   D} more fish than can be replaced by natural means.

10. Which of the following environmental hazards is **not** found in Somalia?
   A} Flash floods and droughts
   B} Plastic paper menace
   C} Erosion
   D} Blizzards and avalanches

©PNEB 2008

• www.somexams.com ✻ info@somexams.com © incooperation woth www.qalinqaad.com

PART TWO: Structured questions (50 MARKS)

Instructions: Answer all **ten** questions in the space provided.

Question 1.

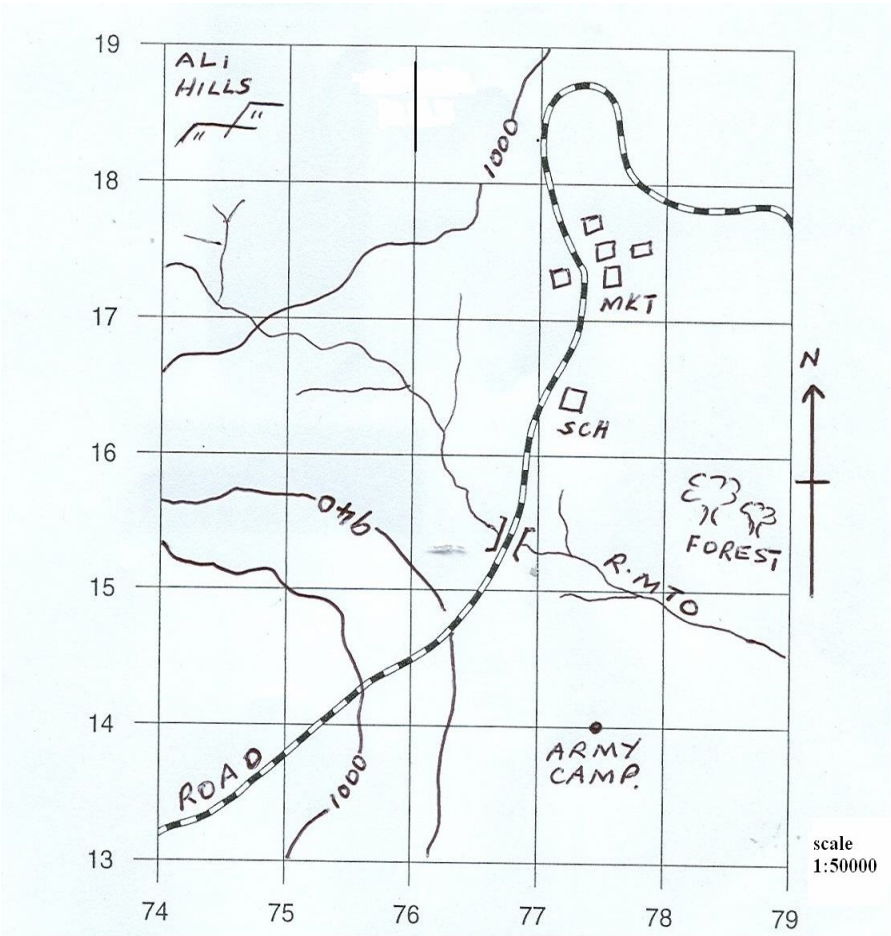

Use the map below to answer the questions which follow.

a] Give a six figure grid reference for the position of the Army camp [1mark]

---

b] State the drainage pattern depicted by river Mto. [1 mark]

©PNEB 2008

• www.somexams.com ✳ info@somexams.com © incooperation woth www.qalinqaad.com

c] State the general direction in which river Mto flows. [1mark]

d] Taking one grid square to be one square kilometre, calculate the area to the North of Northing 16. [1 mark]

e] Determine the contour interval of the area covered by the map. [1 mark]

Question 2

a] Briefly explain how *exfoliation* type of physical weathering occurs. [3 marks]

b] List any **two** advantages of weathering to man. [2 marks]

©PNEB 2008

• www.somexams.com ✻ info@somexams.com © incooperation woth www.qalinqaad.com

SOM EXAMS

Question 3

a] What is *desertification*? [2 marks]

b] With reference to Puntland, suggest ways by which desertification can be controlled. [3 marks]

Question 4

a] What is *nomadic pastoralism?* [2 marks]

b] List any **three** factors that determine the distribution of cattle in Puntland. [3 marks]

©PNEB 2008

• www.somexams.com ✻ info@somexams.com © incooperation woth www.qalinqaad.com

SOM EXAMS

Question 5

If you were asked to plan a *new town* in your area, what factors would you consider? List any **five**. [5 marks]

Question 6

a] Define the term *trade* . [2 marks]

b] List **three** problems that Puntland faces in an effort to develop external trade. [3marks].

Question 7

a] What is *tourism*? [1 mark]

©PNEB 2008

• www.somexams.com ✻ info@somexams.com © incooperation woth www.qalinqaad.com

b] State **two** tourist attractions in Somalia. [2 marks]

c] Suggest **two** ways in which tourism can be improved in Somalia. [2 marks]

Question 8

The following is a list for sources of energy.

Wind, biomass, water, tide, petroleum, solar, geothermal, gas, coal, wood

Categorize the sources into renewable and non-renewable. [5 marks]

Renewable sources	Non- Renewable sources

©PNEB 2008

• www.somexams.com ✻ info@somexams.com © incooperation woth www.qalinqaad.com

SOM EXAMS

Question 9

The table below shows production of crops in an African country for a period of five years. Study the table and answer the questions which follow.

Crop production [in thousands of tonnes]

	1999	**2000**	**2001**	**2002**	**2003**
Maize	124	167	158	111	82
Sorghum	33	20	45	12	12
Wheat	15	23	37	19	13
Beans	9	14	8	4	4
Peas	3	3	4	3	3

a] What is the difference in output between maize in 2001 and wheat in 1999? [1 mark]

b] What is the total amount of crop production for the five years? [1 mark]

©PNEB 2008

• www.somexams.com ✻ info@somexams.com © incooperation woth www.qalinqaad.com

c] Calculate the average yearly production of maize. [1 mark]

d] State any **two** physical conditions that are necessary for the successful growth of wheat . [2 marks]

Question 10

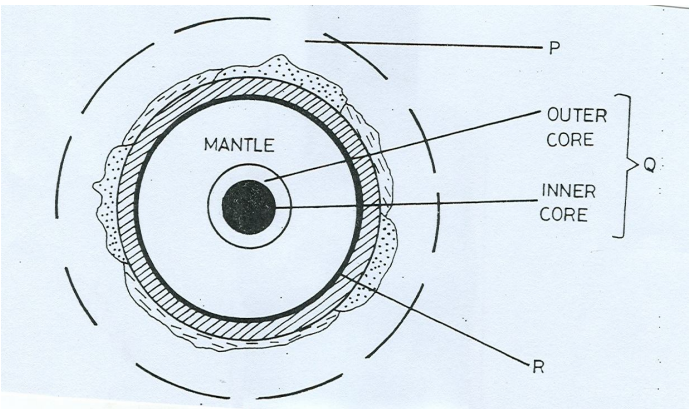

The diagram below represents the structure of the earth. Use it to answer the questions which follow.

a] Name the parts marked **P** and **Q** [2 marks]

P **Q**

b] State **three** characteristics of the part marked **P** [3 marks]

©PNEB 2008

• www.somexams.com ✻ info@somexams.com © incooperation woth www.qalinqaad.com

SOM EXAMS

PART THREE: EXTENDED QUESTIONS [40 MARKS]

Instructions: Answer any **two** questions only. Write your answer in the space provided. Each question is worth 20 marks.

Question 1

a] Explain any **five** benefits of forests to man. [10 marks]

©PNEB 2008

• www.somexams.com ✻ info@somexams.com © incooperation woth www.qalinqaad.com

b] Discuss any **five** characteristics of the equatorial rain forests. [10 marks]

©PNEB 2008

• www.somexams.com ✻ info@somexams.com © incooperation woth www.qalinqaad.com

Question 2

a] Suggest and explain any **five** reasons why more industries need to be established in Somalia. [10 marks]

b] Explain any **five** problems associated with industrialization. [10marks]

©PNEB 2008

• www.somexams.com ✻ info@somexams.com © incooperation woth www.qalinqaad.com

Question 3

a] Discuss factors that have influenced distribution of population in Puntland

[10 marks]

©PNEB 2008

• www.somexams.com ✻ info@somexams.com © incooperation woth www.qalinqaad.com

b] Discuss any **five** effects of rapid population growth in any other developing country of your choice. [10marks]

©PNEB 2008

• www.somexams.com ✻ info@somexams.com © incooperation woth www.qalinqaad.com

SOM EXAMS

Question 4

a] State and explain **five** characteristics of plantation agriculture. [10 marks]

©PNEB 2008

• www.somexams.com ✻ info@somexams.com © incooperation woth www.qalinqaad.com

b] Explain any **five** disadvantages associated with plantation farming.

[10 marks]

END

©PNEB 2008

• www.somexams.com ✻ info@somexams.com © incooperation woth www.qalinqaad.com