MINISTRY OF EDUCATION AND HIGHER EDUCATION

FORM FOUR EXAMS, 2017

BIOLOGY

2017

P/LAND NATIONAL EXAMINATION BOARD

MINISTRY OF EDUCATION AND HIEGHER EDUCATION
PUNTLAND NATIONAL EXAMINATIONS BOARD

Code Number [ ]

FORM FOUR EXAMINATION 2017
Time 2 hours AND 10 minutes for reading

BIOLOGY

Instructions to candidates

- Answer all the questions
- This paper consists of 15 pages, count it and if any is missing inform your invigilator
- Do not write your **name and roll number** on the exam paper
- Make sure that **student's profile** is attached to the exam paper, if not, inform you invigilator.
- No extra paper is allowed. Rough work can be done on page 1. This will not be marked.
- If you make a mistake, **cross out the incorrect** answer and **write your correct answer.**

This exam paper consists of following Sections

Sections	Marks
Section A : Multiple Choice	10 marks
Section B: Structured Question	90 marks
	TOTAL: 100 MARKS

For the markers only

SECTIONS	MARKS
Section A	
Section B	
TOTAL	%

SOM EXAMS

Use this page for rough work, it will not be marked.

©PNEB,2017

SOM EXAMS
www.somexams.com info@somexams.com © In cooperation with qalinqaad.com

SECTION A: MULTIPLE CHOISE QUESTIONS

10 MARKS

Circle the correct answer

1. Scurvy is caused by lack of

   A) Vitamin A
   B) Vitamin B
   C) Vitamin C
   D) Vitamin D

2.

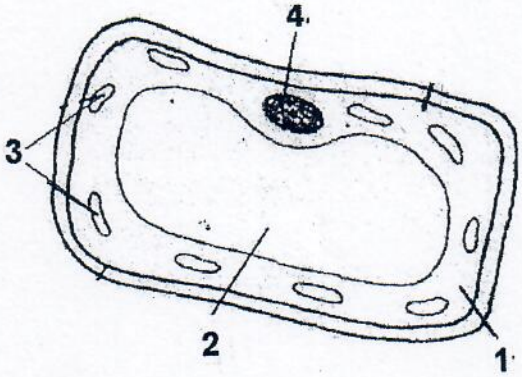

The diagram below shows a plant cell in which part does photosynthesis takes place?

   A) 1
   B) 4
   C) 2
   D) 3

3. Which chemical element is found only in proteins?

   A) Carbon
   B) Hydrogen
   C) Nitrogen
   D) Oxygen

4.

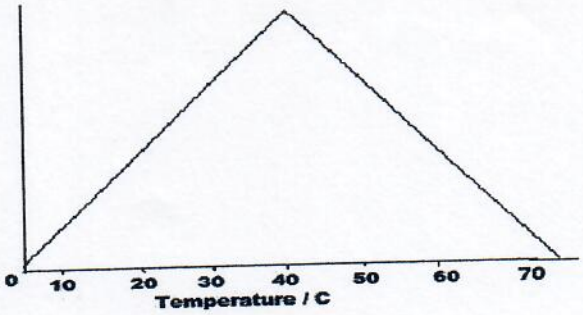

The graph below shows the effect of temperature on the activity of an enzyme What is the optimum temperature?

   A) 10 ^{0}C
   B) 40 ^{0}C
   C) 0 ^{0}C
   D) 70 ^{0}C

5.

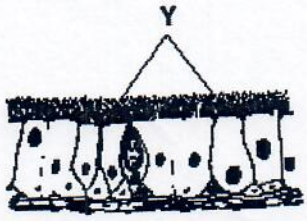

The diagram below shows some cells from the lining of the trachea in the respiratory tract.
   What is the function of the structures labeled Y?

   A) Moving mucus
   B) Absorbing oxygen
   C) Killing microorganisms
   D) Trapping bacteria

©PNEB,2017

SOM EXAMS

www.somexams.com info@somexams.com © In cooperation with qalinqaad.com

6. The chemical needed for testing glucose is
   A) Biuret solution
   B) Benedict's solution
   C) Iodine
   D) Ethanol

7. The table below shows the blood groups of 200 students. What percentage of students had blood group AB?

Blood group	Number of students
O	94
A	84
B	16
AB	6

   A) 3%
   B) 6%
   C) 12%
   D) 53%

8. Which of the following shows the correct DNA base pairing

A	B	C	D
A–C	A–T	A–G	A–T
C–G	C–G	C–G	C–G
G–C	G–T	G–A	G–C
T–A	T–A	T–A	T–A

9.

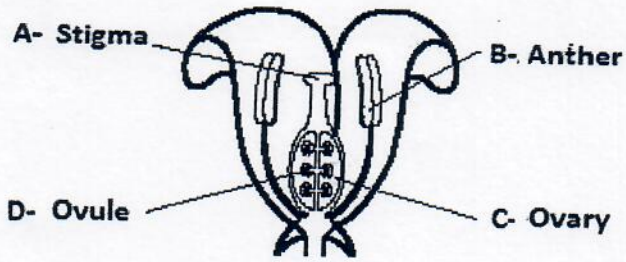

The diagram below shows the structure of a flower, where are the male gametes produced?

10.

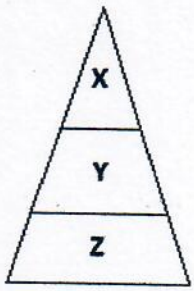

There is a lot less energy at level **X** in the pyramid because
   A. there are fewer organisms at this level
   B. energy is stored at each level
   C. energy is lost at each level
   D. the organisms are bigger at this level

©PNEB,2017
SOM EXAMS
www.somexams.com info@somexams.com © In cooperation with qalinqaad.com

SECTION B: STRUCTURE QUESTIONS **90 MARKS**

QUESTION ONE: INTRODUCTION TO BIOLOGY **5 MARKS**

a)

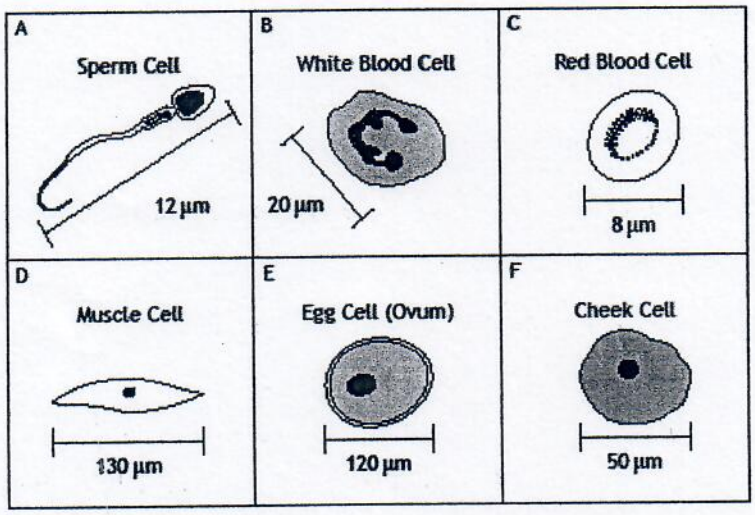

The diagrams below show examples of some types of specialized cells from the human body.

The cells are not drawn to the same scale.

(µm = micrometre)

a)

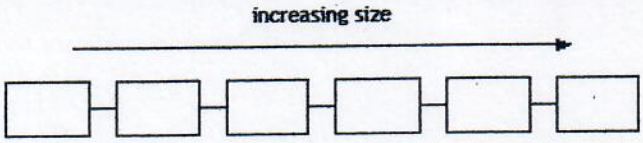

Put letters in the boxes below to arrange the cells in order of size. 3 MARKS

Choose one of the following cell types by circling it.

Sperm cell **egg cell** **red blood cell**

ii) Describe the function of the chosen cell and explain how its specialization allows it to carry out that function.

Function

_____

_____

_____ 2 Marks

©PNEB,2017

SOM EXAMS

www.somexams.com info@somexams.com © In cooperation with qalinqaad.com

QUESTION TWO: DIVERSITY OF ORGANISM 7 MARKS

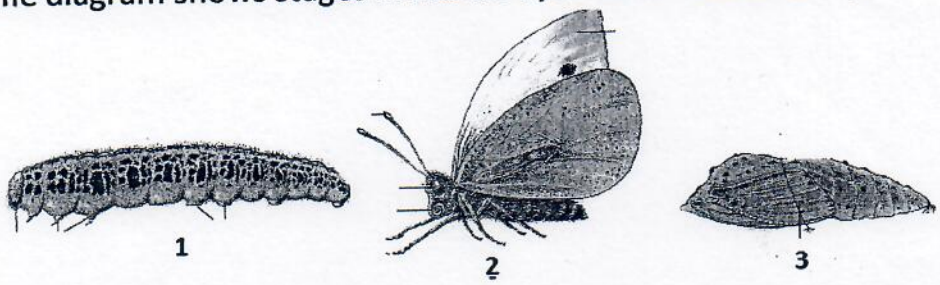

The diagram shows stages in the life cycle of white butterfly

a)

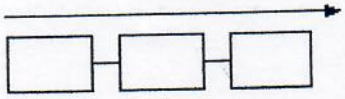

Put numbers in the boxes below to arrange life cycle in order of age. 3MARKS

increasing age

b) Plants can be divided into shoot and root system. to what directional stimuli do these respond

I) Roots

_____ 1 Mark

II) Shoots

_____ 1 Mark

c) Name the plant organs which are

I) Positively phototrophic

_____ 1 Mark

II) Positively geotropic

_____ 1 Mark

©PNEB,2017
SOM EXAMS
www.somexams.com info@somexams.com © In cooperation with qalinqaad.com

QUESTION THREE: ECOLOGY AND ECOSYSTEM **9 MARKS**

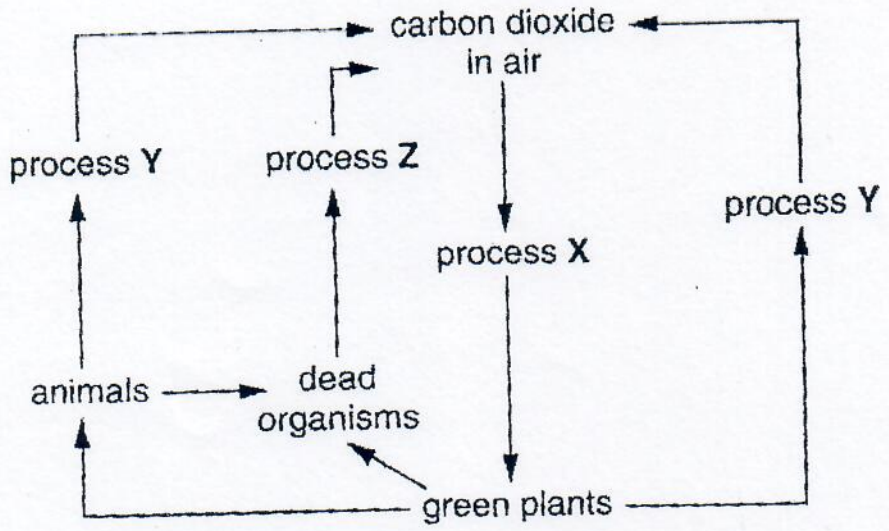

This is a diagram of the carbon cycle.

a) Name the process X and Y

X. _____ 1 Mark

Y. _____ 1 Mark

b) How does carbon transfer from green plants become part of the body of an animal?

_____

_____ 2 marks

c) How does carbon in coal become part of carbon dioxide in air?

_____

_____ 2 marks

d) What environmental problem does this carbon dioxide cause?

_____

_____ 2 Marks

e) Define the meaning of "ecology"?

_____

_____ 1 Mark

©PNEB,2017

SOM EXAMS

www.somexams.com info@somexams.com © In cooperation with qalinqaad.com

QUESTION FOUR: PLANTS **11 MARKS**

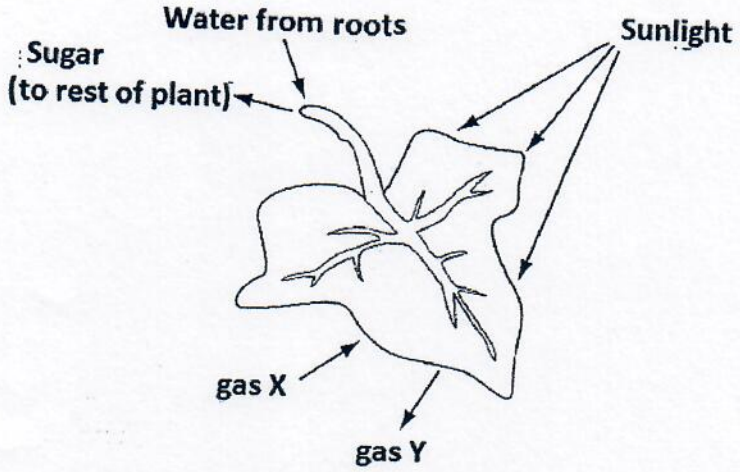

The diagram below shows a plant leaf during photosynthesis

a) Name

i) Gas X_____ 1 Mark

ii) Gas Y_____ 1 Mark

b) Name the tissue that transports:

i) Water into the leaves

_____ 1 Mark

ii) Sugar out of the leave

_____ 1 Mark

c) State the raw materials of photosynthesis.

_____

_____ 3 Marks

d) Why sun light is necessary for photosynthesis?

_____

_____

_____ 2 Marks

e) Name the green chemical which plants need to carry out photosynthesis.

_____ 2 Marks

©PNEB,2017

SOM EXAMS

www.somexams.com info@somexams.com © In cooperation with qalinqaad.com

QUESTION FIVE: GENETICS AND INHERITANCE 14 MARKS

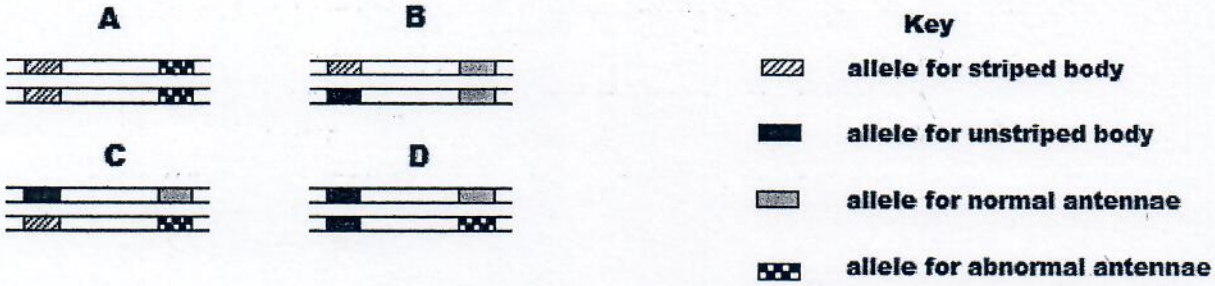

The diagrams below show the same sections of matching chromosomes found in four flies, A, B, C and D

a) Which fly is

i) Homozygous for body pattern and heterozygous for antennae type?
_____ 2 Marks

ii) Heterozygous for body pattern and heterozygous for antennae type?
_____ 2 Marks

iii) Homozygous for body pattern and homozygous for antennae type?
_____ 2 Marks

b)

i) What is mutation?
_____
_____ 2 Marks

ii) Give one cause of mutations
_____ 1 Mark

iii) Use the correct words '***Homozygous dominant, Heterozygous*** and ***Homozygous recessive***' to describe the following gene combinations **Aa , AA, aa.**

Aa_____ 1 Mark

AA_____ 1 Mark

aa_____ 1 Mark

c) Where would you expect meiosis to be taking place in

i) Human male _____ 1 Mark

ii) Human female _____ 1 Mark

©PNEB,2017
SOM EXAMS
www.somexams.com info@somexams.com © In cooperation with qalinqaad.com

QUESTION SIX: HUMAN PHYSIOLOGY- CIRCULATORY SYSTEM 5 MARKS

The boxes below show parts of the circulatory system

A Vein	B red blood cell	C plasma
D valve	E white blood cell	F artery

Which part

a) Prevents blood from flowing backwards?

Letter_____ 1 Mark

b) Carries blood back to the heart?

Letter_____ 1 Mark

c) Protects the body by destroying bacteria?

Letter_____ 1 Mark

d) Contain approximately 90% water

Letter_____ 1 Mark

e) Carry oxygen

Letter_____ 1 Mark

QUESTION SEVEN: TAXONOMY 4 MARKS

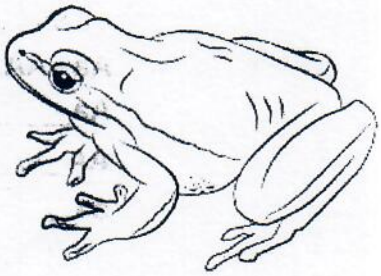

The diagram below shows a frog.

a) Where frog does uses its gaseous exchange?

_____1Mark

b) How many leg does frog has?

_____1 Mark

c) Name it's phylum

_____ 1 Mark

©PNEB,2017

SOM EXAMS

www.somexams.com info@somexams.com © In cooperation with qalinqaad.com

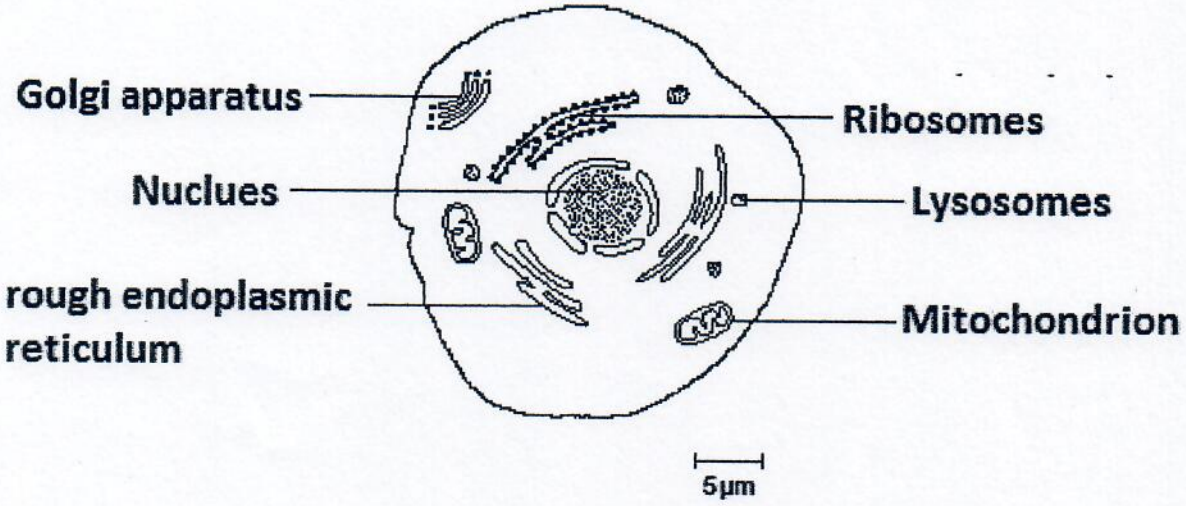

QUESTION EIGHT: CELL BIOLOGY 5 MARKS

In the following diagram of an animal cell, cell structures are labelled **A–G.**

Select one organelle from picture which is most closely associated with each of the following cell processes:

a) it's largest cell organelle(controls cell)

_____1 Mark

b) site of aerobic respiration which make ATP

_____1 Mark

c) are site of protein synthesis

_____1 Mark

d) responsible for the digestion of unwanted structure

_____1 Mark

e) are used to make lysosomes

_____1 Mark

©PNEB,2017

SOM EXAMS

www.somexams.com info@somexams.com © In cooperation with qalinqaad.com

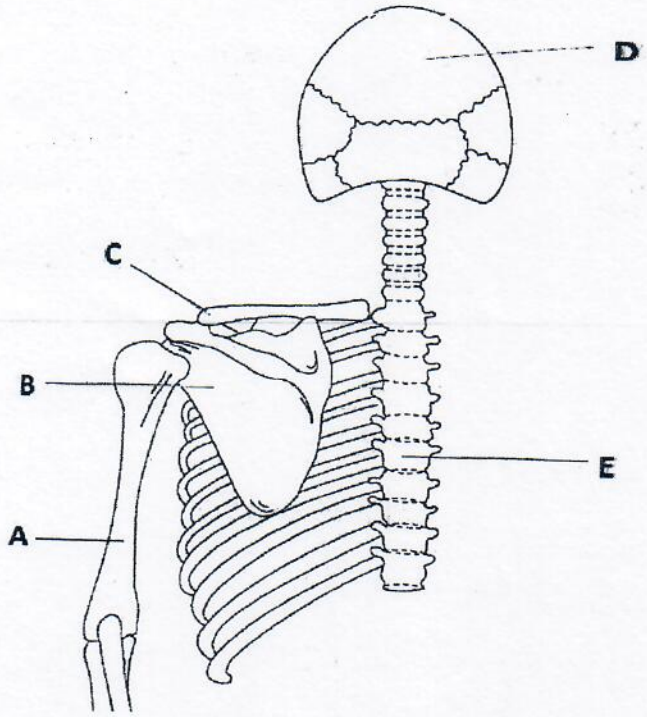

QUESTION NINE: HUMAN PHYSIOLOGY- SKELETAL SYSTEM 6 MARKS

The diagram below shows part of human skeleton viewed from behind.

a) Name the parts labeled D and E

D_____ 1 Mark

E_____ 1 Mark

b) Explain the function of part D?

_____

_____

_____ 2 Marks

c) Name the type of joints found at the shoulder?

_____ 2 Marks

©PNEB,2017
SOM EXAMS
www.somexams.com info@somexams.com © In cooperation with qalinqaad.com

QUESTION TEN: HEALTH AND DISEASES **12 MARKS**

Some common diseases are listed below 10 Marks

Typhoid	**Malaria**	**whooping cough**	**Measles**
syphilis	**sleeping sickness**	**athletes food**	
cholera	**Aids** **ringworm**		

a) Classify the type of organism that causes each of the above diseases

Microbes	**Diseases**
1. Bacteria	
2. Virus	
3. Fungus	
4. Protozoa	

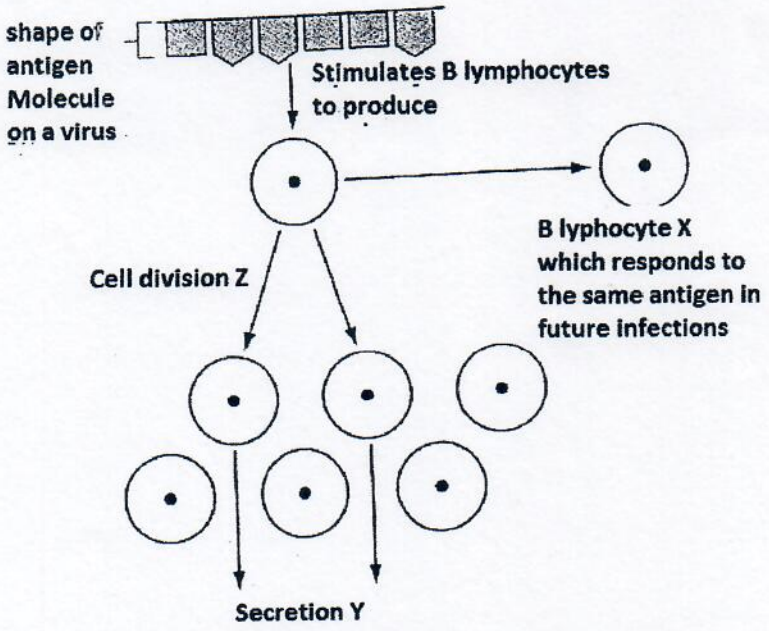

The following diagram show how immune response is stimulated by antigen

Indentify

I) The type of cell division at **Z**_____ 1 Mark

II) The product secreted at **Y**_____ 1 Mark

©PNEB,2017
SOM EXAMS
www.somexams.com info@somexams.com © In cooperation with qalinqaad.com

QUESTION ELEVEN: BIOTECHNOLOGY 4 MARKS

Complete the sentence below by putting the correct words from list

Biotechnology Fermentation Bacteria Yeast

a) The pasteurized milk is then fermented by adding of _____

b) The process which can sugar can be converted into alcohol_____

c) The application of biological organism _____

d) The micro-organism used in bread-making_____

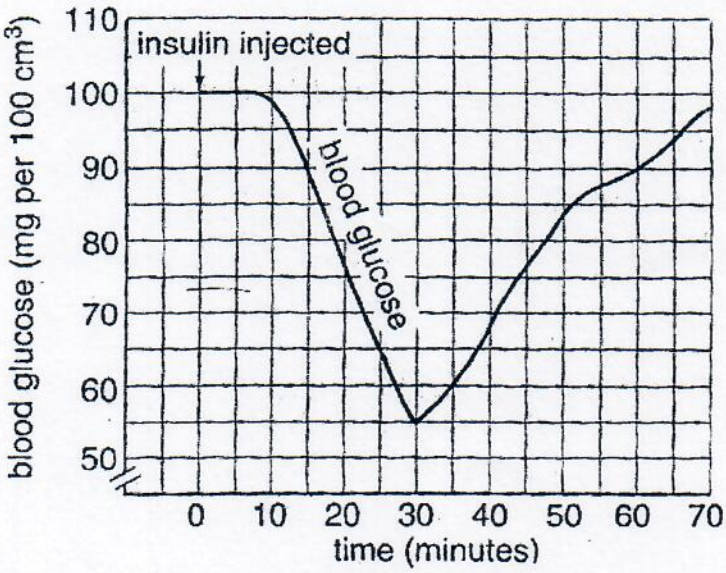

QUESTION TWELVE ENDOCRINE SYSTEM 8 MARKS

The graph below shows the effect of injecting 1 unit of insulin into a person. The concentration of glucose in the blood was measured at regular intervals.

a) What was the lowest value of blood glucose?

_____ 1 Mark

b) At what time was recorded when blood glucose is 90 mg/cm^3

_____ 1 Mark

©PNEB,2017
SOM EXAMS
www.somexams.com info@somexams.com © In cooperation with qalinqaad.com

c) What causes the blood glucose to fall?

_____

_____ 2 Marks

d)

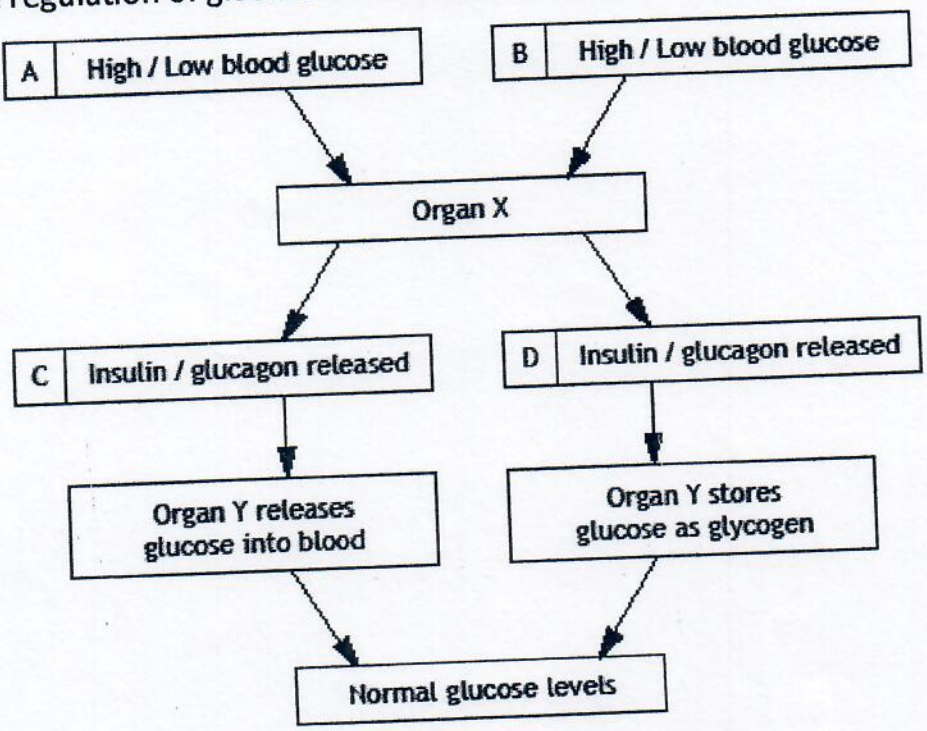

The regulation of glucose in the blood is represented in the diagram below.

i) Identify organs X and Y

Organ X_____ 1 Mark

Organ Y_____ 1 Mark

ii) Insulin and glucagon are hormones.

Describe two features of hormones.

1._____

_____ 1 Mark

2._____

_____ 1 Mark

©PNEB 2017

SOM EXAMS
www.somexams.com info@somexams.com © In cooperation with qalinqaad.com

END

©PNEB,2017

SOM EXAMS

www.somexams.com info@somexams.com © In cooperation with qalinqaad.com